Name _____

Date _____

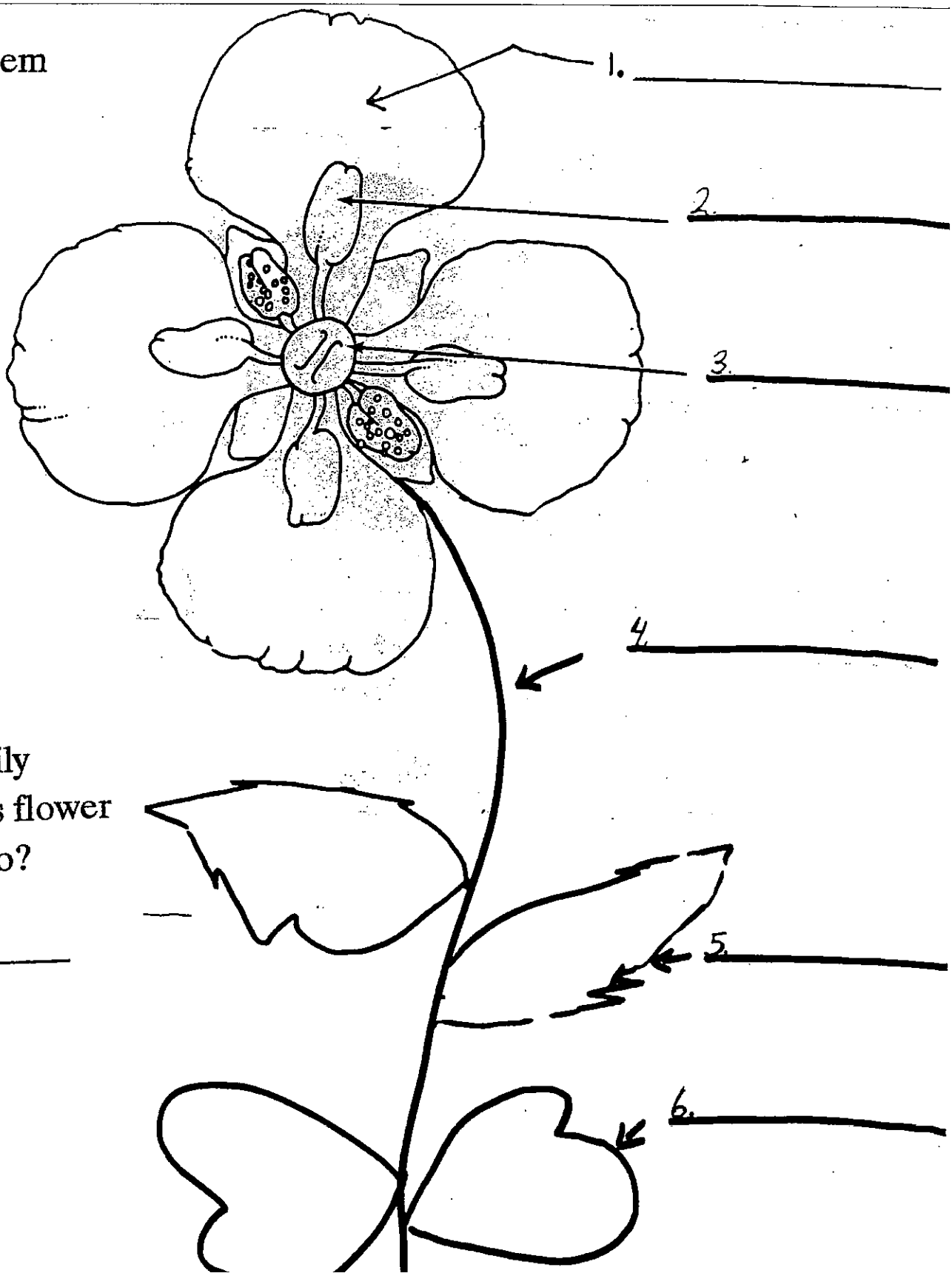

Label these parts:

Stigma, Anther, Seed Leaf, True Leaf, Petal,

Stem

7. What family does this flower belong to?

_____

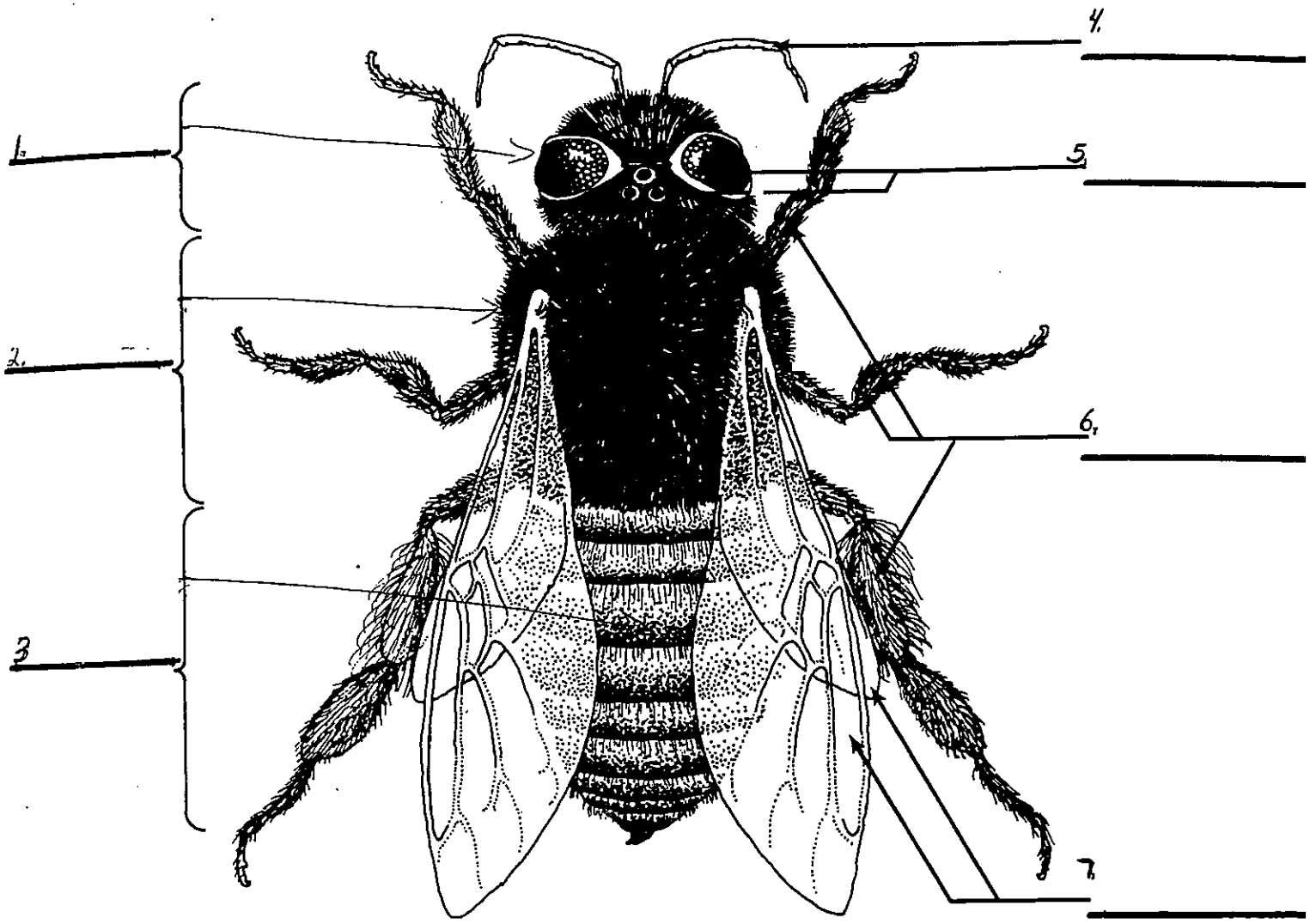

Label these Parts:

legs, wings, antenna, eyes, thorax,

abdomen, head,

Name_____ Science

Date _____ Plants & Bees Quiz

1) Insects have _____ main body parts. They are the:
(how many)

a. _____

b. _____

c. _____

2) Bees have _____ wings.
(how many)

3) Bees have _____ legs.
(how many)

4) Workers bees are: Male or Female
(circle one)

5) Drone bees are: Male or Female
(circle one)

6) The male part of the flower is the: anther or stigma
(circle one)

7) The female part of the flower is the: anther or stigma
(circle one)